Name Date

Counting 20

1

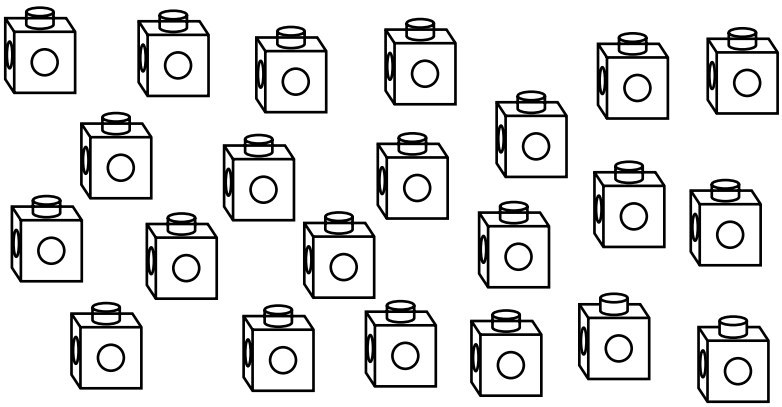

Color 20 cubes.

2

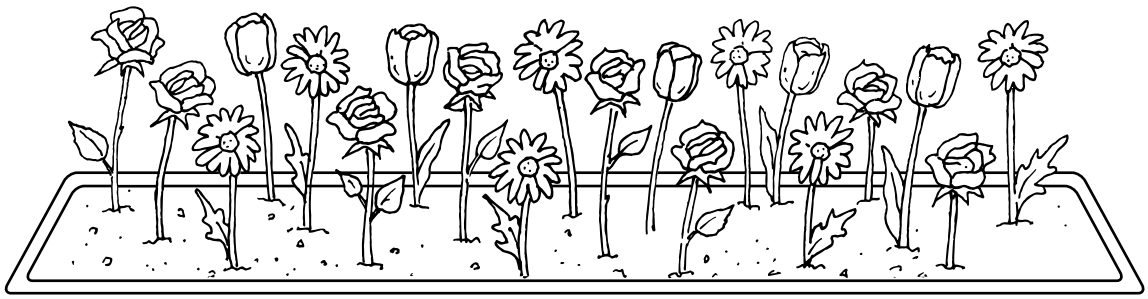

How many flowers are there?

There are _____ flowers.

Mixed Review and Test Prep

3

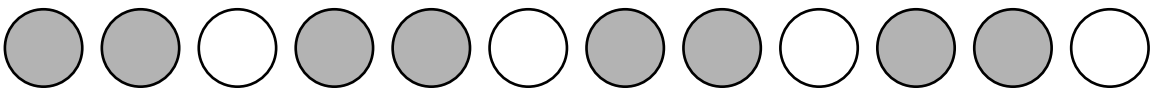

Look at the pattern.
How many white counters are there?

12	8	5	4
Ⓐ	Ⓑ	Ⓒ	Ⓓ

© Pearson Education, Inc.