Name Date

More Spots

Circle the puppy on the right that has more spots than the puppy on the left.

1

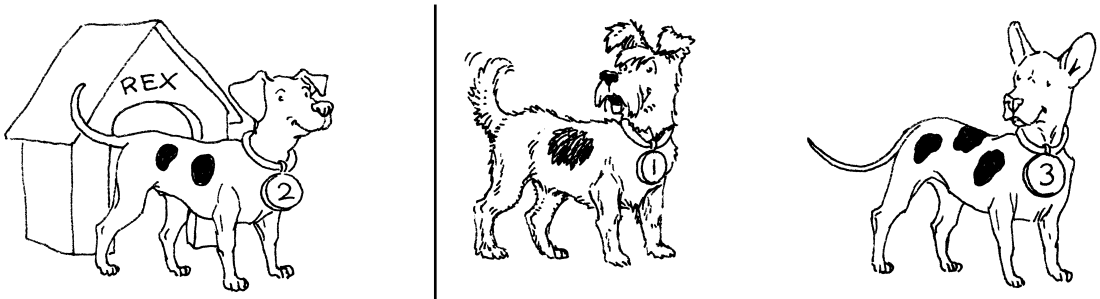

2

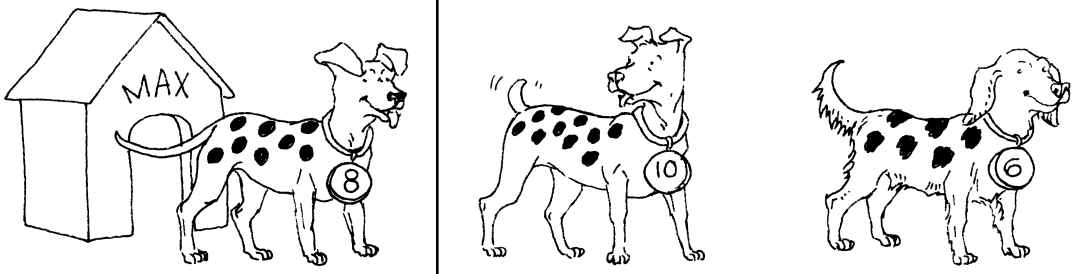

3

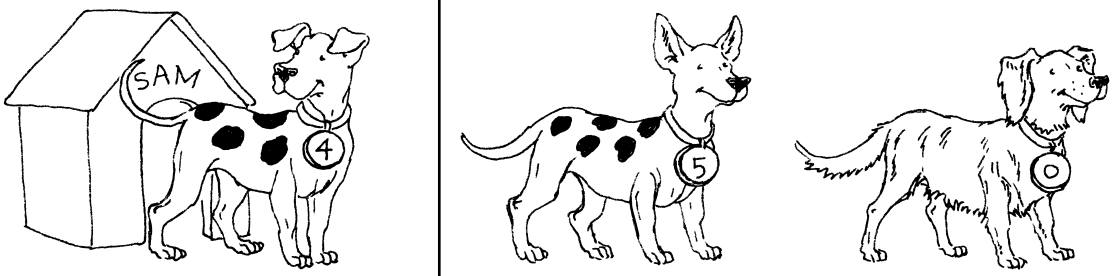

Mixed Review and Test Prep

4

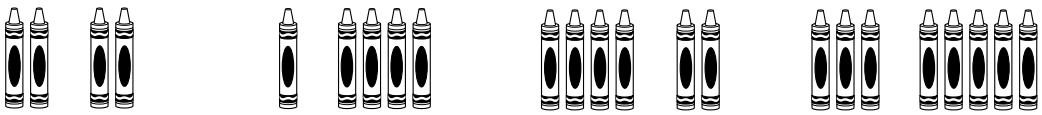

Which picture shows 5 crayons in all?

Ⓐ Ⓑ Ⓒ Ⓓ

© Pearson Education, Inc.