Name Date

Building Number Sense

# How Many Cubes?

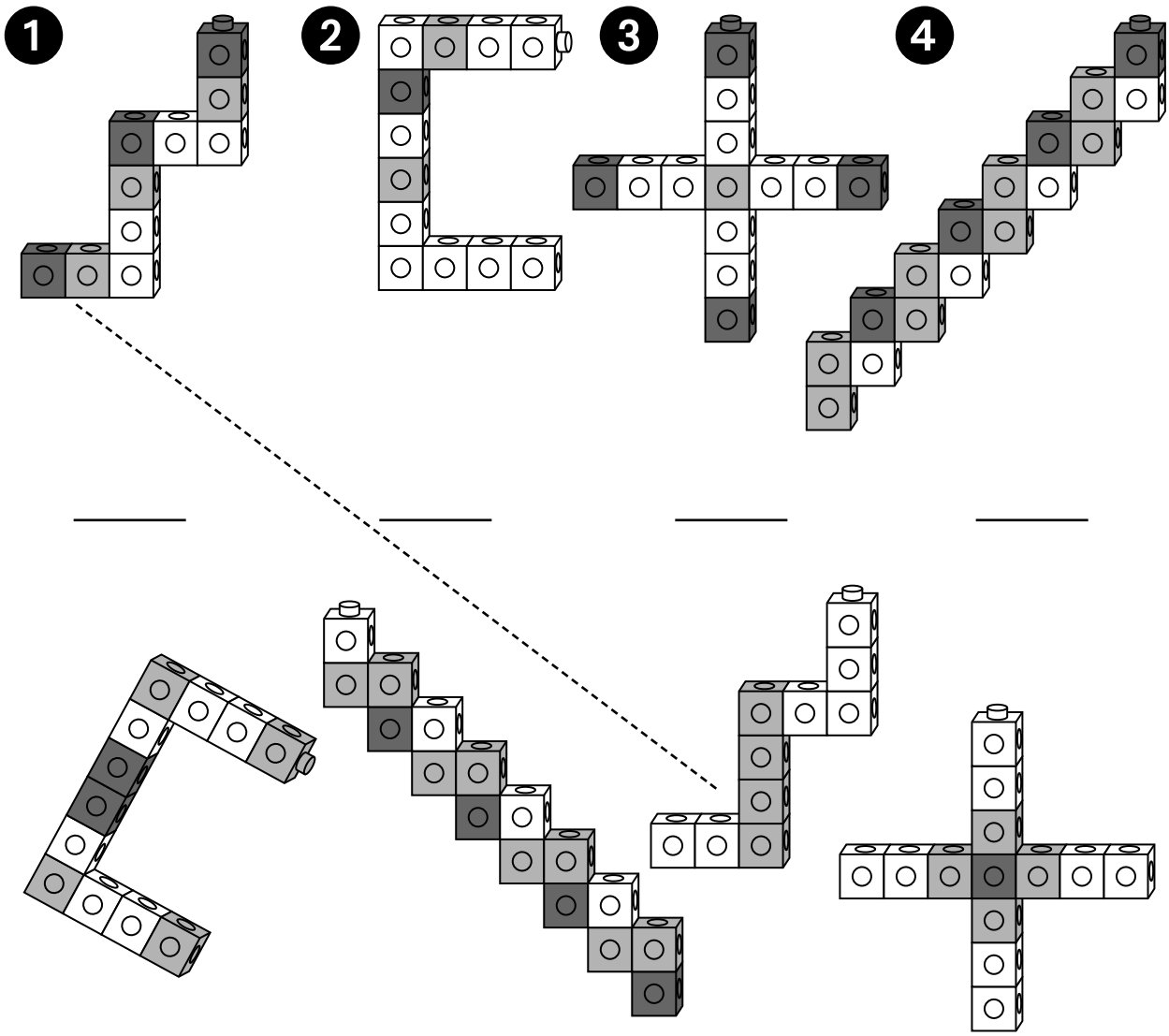

Write how many cubes are in each model in the top row. Then draw a line to the matching model in the bottom row.

(HINT: The colors do not have to match.)

© Pearson Education, Inc.