Name Date

Building Number Sense

15 Is the Number

Draw dots so there are 15 in all. Write how many dots in each part.

1 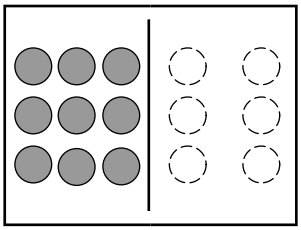

9 6

2 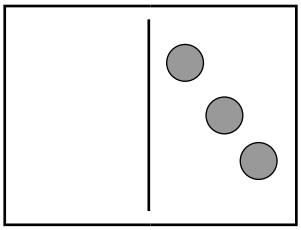

3 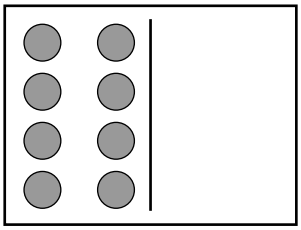

4 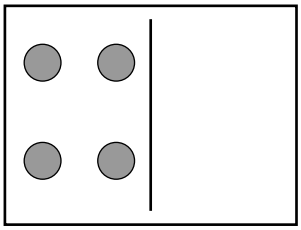

5 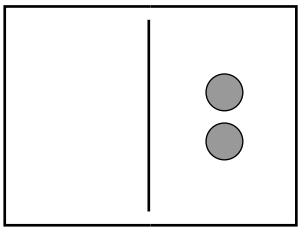

6 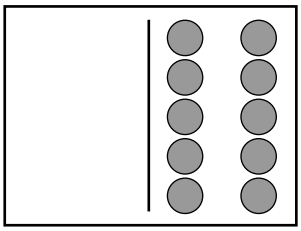

Mixed Review and Test Prep

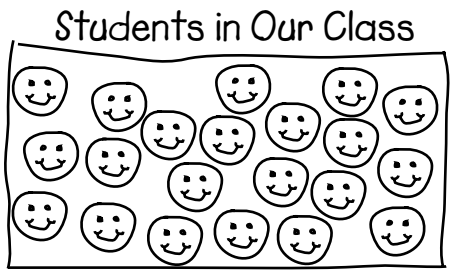

7 How many students are in this class?

24 Ⓐ 22 Ⓑ 21 Ⓒ 19 Ⓓ

© Pearson Education, Inc.