Name Date

Let's Make a Copy

Look at the shape.
Make the same shape
on the grid.

1 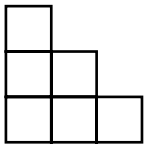

2 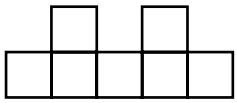

3 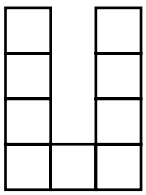

4 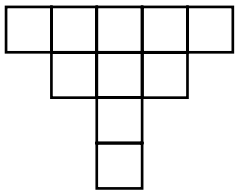

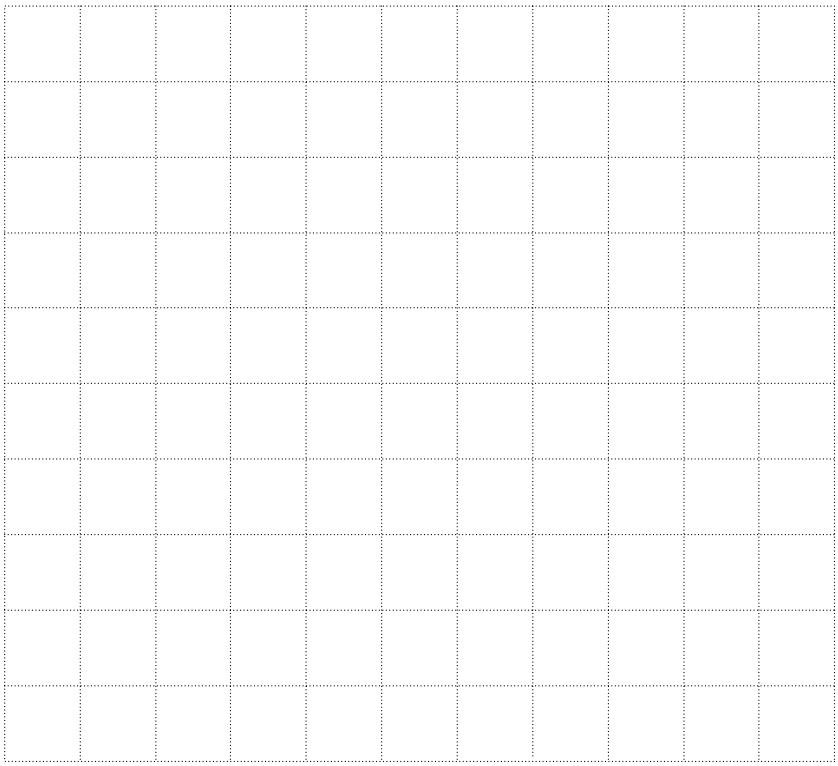

Mixed Review and Test Prep

Not Here Today
Kim Brighid Rocco

5 There are 23 children in the class.
Three children are **not** here today.
How many children **are** here today?

26 Ⓐ 23 Ⓑ 21 Ⓒ 20 Ⓓ

© Pearson Education, Inc.