Name Date

What Comes Next?

Draw the shape that comes next.

1 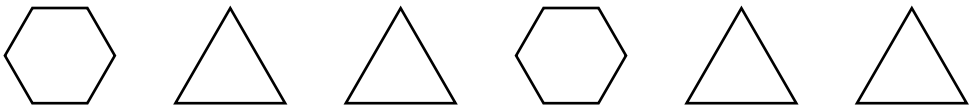 _____

2 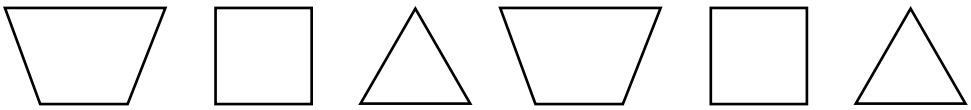 _____

3 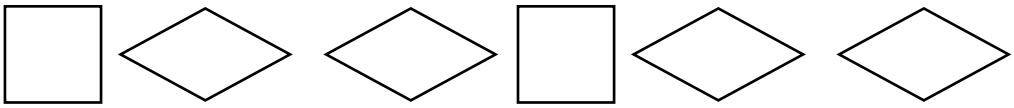 _____

4 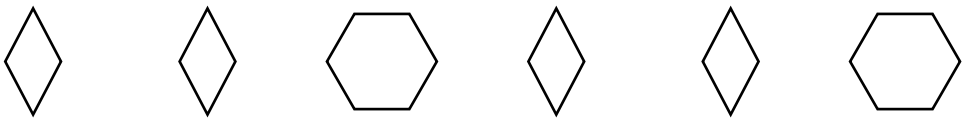 _____

Mixed Review and Test Prep

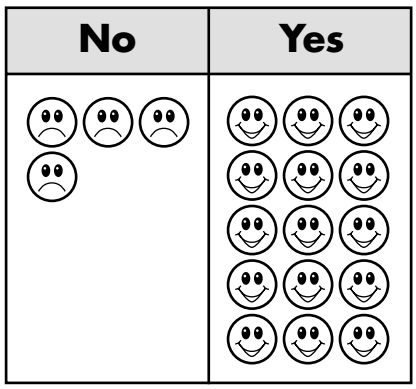

5 How many children like bananas?

4 12 15 19

Ⓐ Ⓑ Ⓒ Ⓓ

Do you like bananas?

6 How many children do **not** like bananas?

19 15 5 4

Ⓐ Ⓑ Ⓒ Ⓓ

© Pearson Education, Inc.